Name: _____ Date: _____

Addition

Count/draw hearts, read/write numbers, find the sum

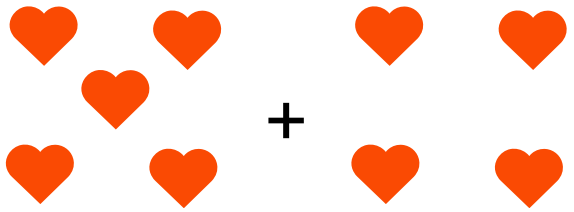

+ ___ + ___ = ___

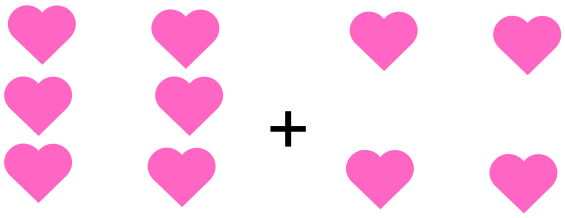

+ ___ + ___ = ___

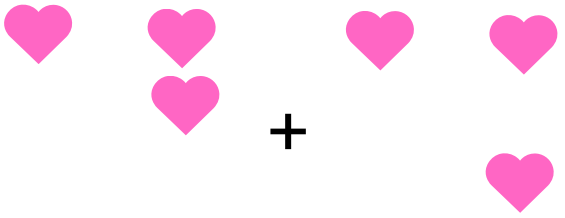

+ 3 + 3 = ___

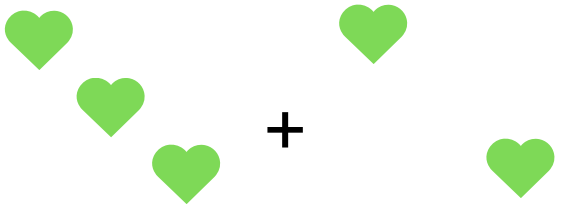

+ ___ + ___ = ___

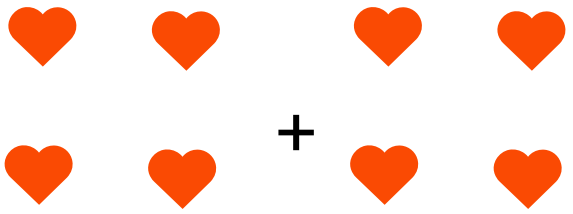

+ 4 + 1 = ___

Name: _____ Date: _____

Addition

Count/draw hearts, read/write numbers, find the sum

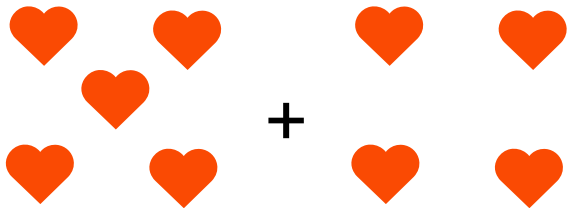

+

5 + 4 = 9

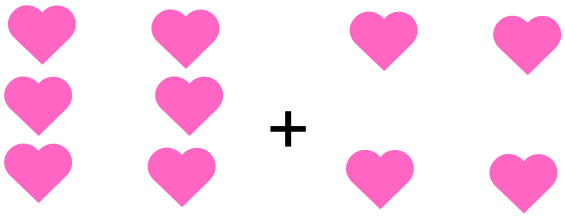

+

6 + 4 = 10

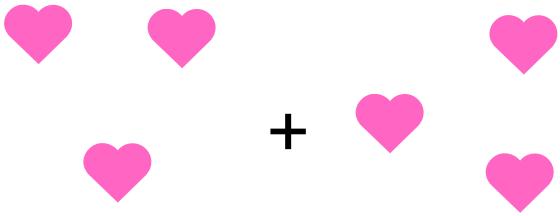

+

3 + 3 = 6

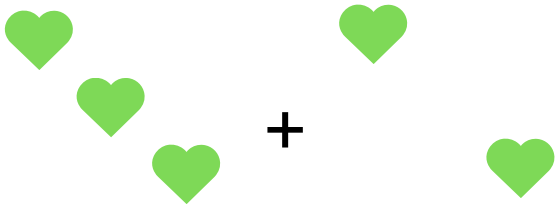

+

3 + 2 = 5

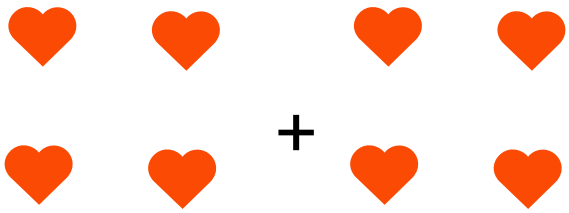

+

4 + 4 = 8