Name: _____ Date _____

Size comparison

Circle the correct answer

Which is bigger?

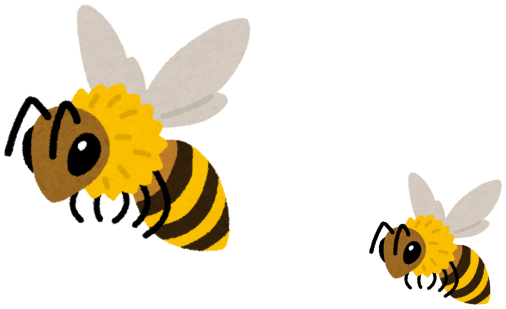

Which is smaller?

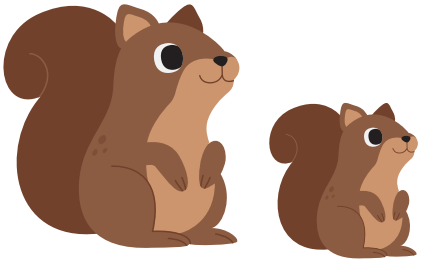

Which is smaller?

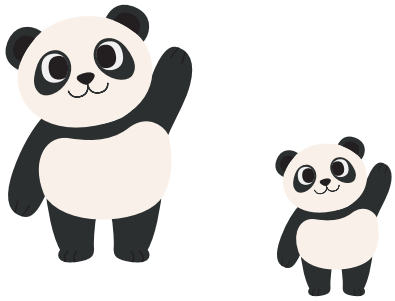

Which is bigger?

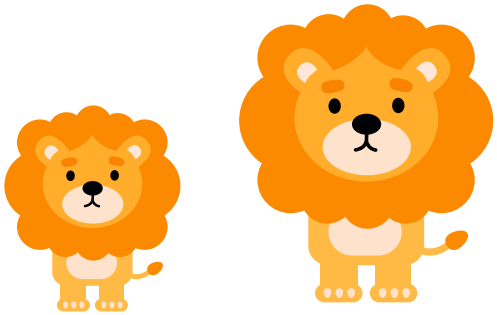

Which is bigger?

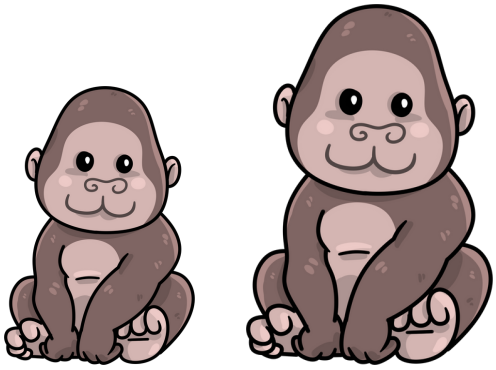

Which is smaller?

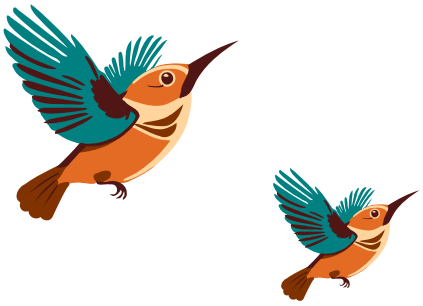