Name:_____ **Date:** _____

Counting plus 1 more

Count the frogs

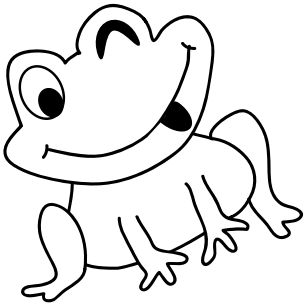

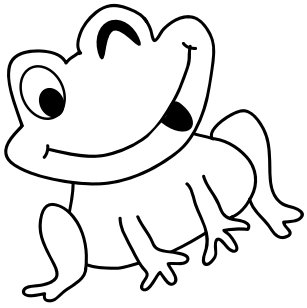

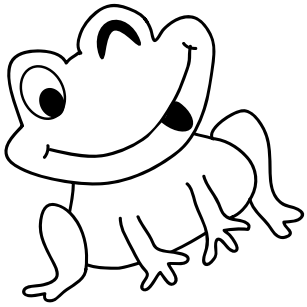

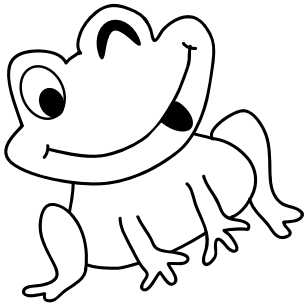

How many frogs are there?

Draw one more frog.

Now, how many frogs are there?